Full Score

Circle of (Perfect) Fifths

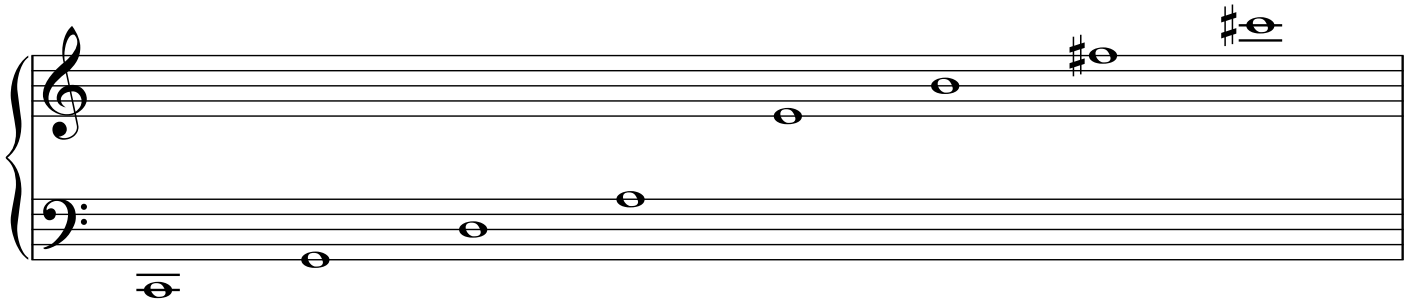

Write eight consecutive ascending perfect fifths starting on C and ending on C#. Use sharps for accidentals.

2

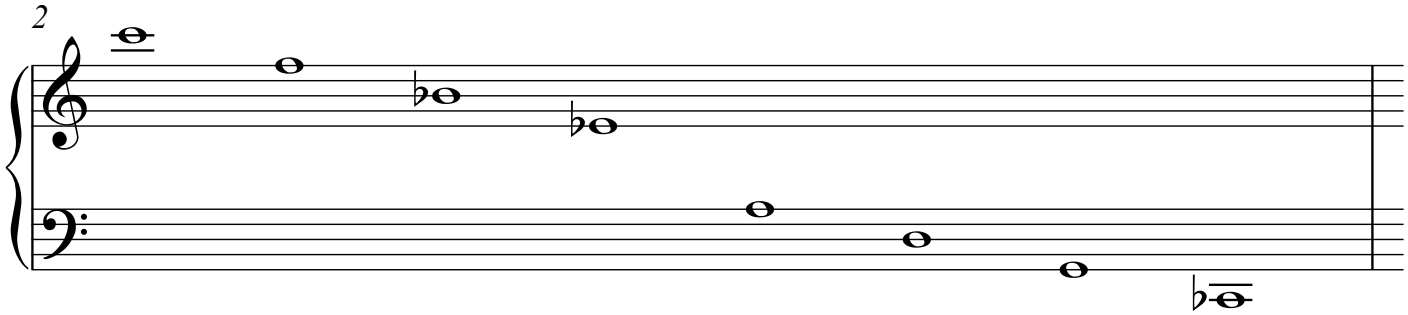

Write eight consecutive descending perfect fifths starting on C and ending on Cb. Use flats for accidentals.

3

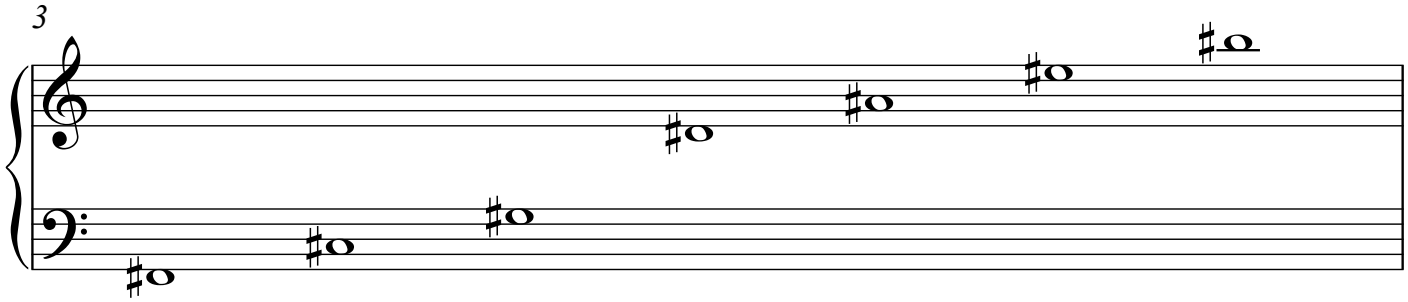

Write seven consecutive ascending perfect fifths starting on F# and ending on B#. Use sharps for accidentals.

4

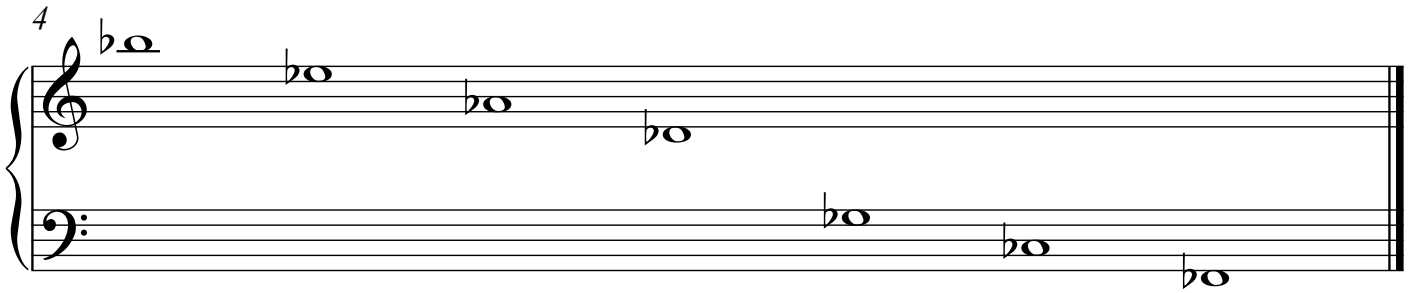

Write seven consecutive descending perfect fifths starting on Bb and ending on Fb. Use flats for accidentals.