Worksheet 14.2 Answers

Triads in Scales

NAME:
DATE:

Label the triad built on each scale degree.
Root: use roman numerals corresponding to the scale degree: i or I, ii or II, iii, III etc.
Major = uppercase roman numeral , I II III IV V VI VII
minor = lower case roman numeral, i ii iii iv v vi vii
diminished = º and lower case,
aurmented = + and upper case.
Examples: IV = major, iv = minor, ivº = diminished, and IV+ = augmented

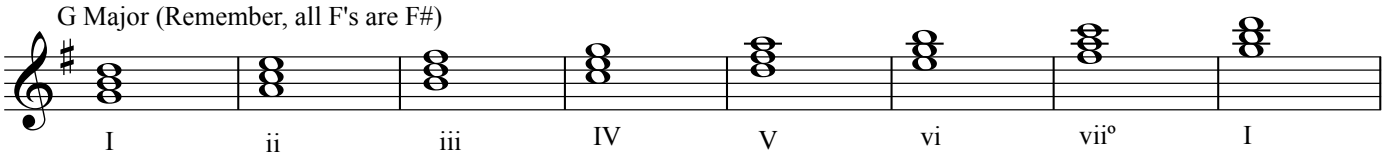

G Major (Remember, all F's are F#)

Which chords are major? **I, IV, V**

Which chords are diminished? **viiº**

Which chords are minor? **ii, iii, vi**

Which chords are augmented?

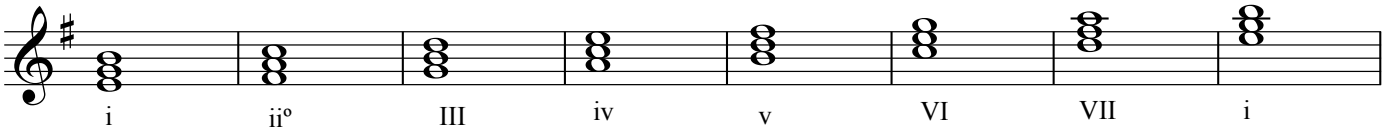

9 E Natural Minor

Which chords are major? **III, VI, VII**

Which chords are diminished? **iiº**

Which chords are minor? **i, iv, v**

Which chords are augmented?

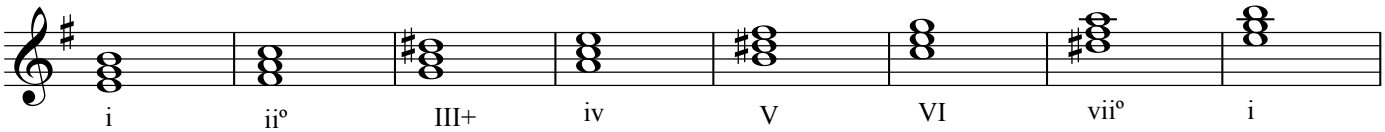

17 E Harmonic Minor

Which chords are major? **V, VI**

Which chords are diminished? **iiº, viiº**

Which chords are minor? **i, iv**

Which chords are augmented? **III+**

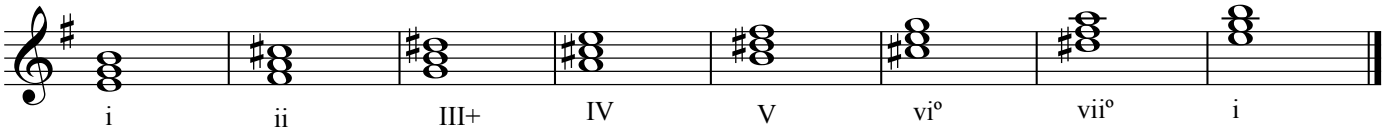

25 E Melodic Minor

Which chords are major? **IV, V**

Which chords are diminished? **viº, viiº**

Which chords are minor? **i, ii**

Which chords are augmented? **III+**