Worksheet 12.2

Interval Transformations

1. Identify the interval on the left by size and quality
2. Alter the interval on the right to create the given interval
3. Use sharps, flats, and naturals as needed

NAME:
DATE:

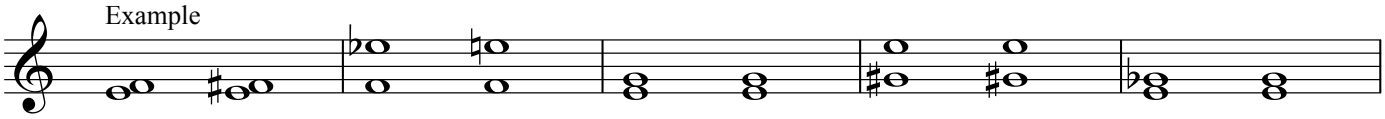

Alter the **upper note** of the interval on the right to create the given interval

m2 to M2 | to M7 | to d3 | to M6 | to m3

6

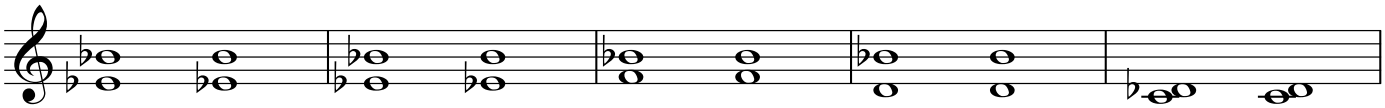

to A5 | to d5 | to A4 | to M6 | to M2

11

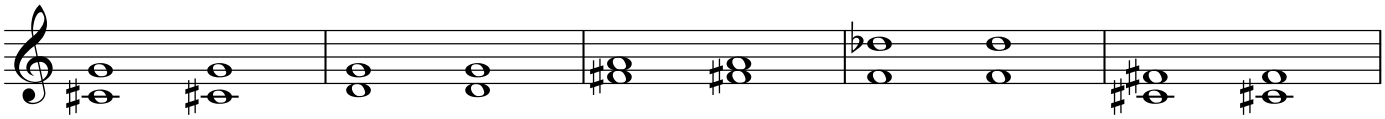

to A5 | to d4 | to M3 | to M6 | to A4

Alter the **lower note** of the interval on the right to create the given interval

16

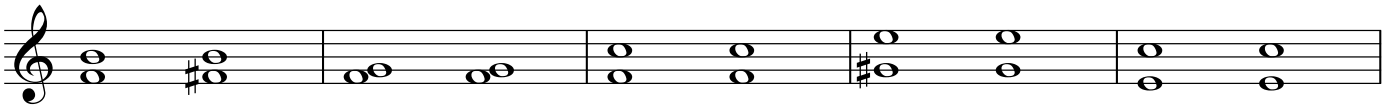

A4 to P4 | to A2 | to d5 | to d6 | to M6

21

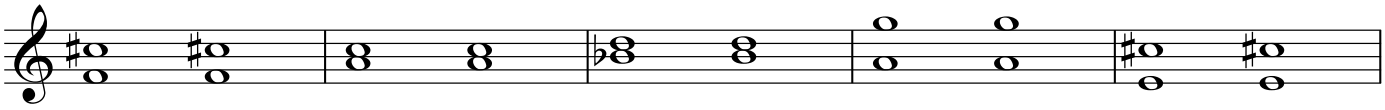

to P5 | to M3 | to m3 | to M7 | to m6

26

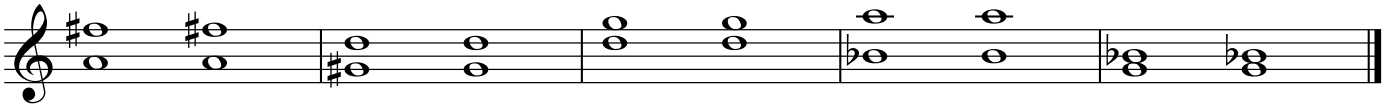

to A6 | to P5 | to A4 | to d7 | to d3